Q1.

Josh has some tiles.

Not actual size

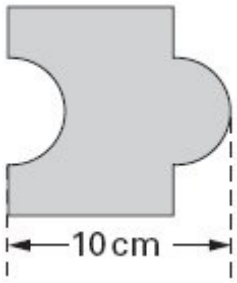

Each tile is 10 cm long.

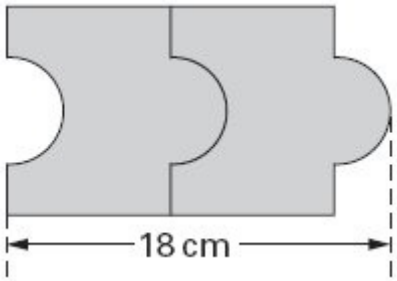

Two tiles fitted together are 18 cm long.

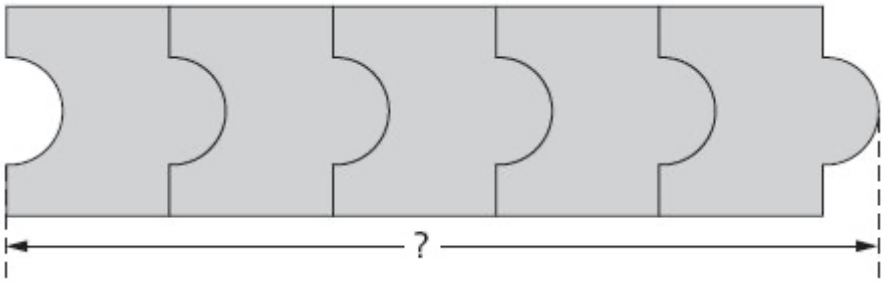

Calculate the length of **five** tiles fitted together.

Show your method

cm

2 marks

Mark schemes

Q1.

Award **TWO** marks for the correct answer of 42

If the answer is incorrect, award **ONE** mark for evidence of appropriate working, eg

18 – 10 = 8

10 + (4 × 8) = wrong answer

OR

10, 18, 26, 34, wrong answer

*Calculation must be performed for the award of **ONE** mark.*

Up to 2

[2]